Which Graph Doesn't Belong?

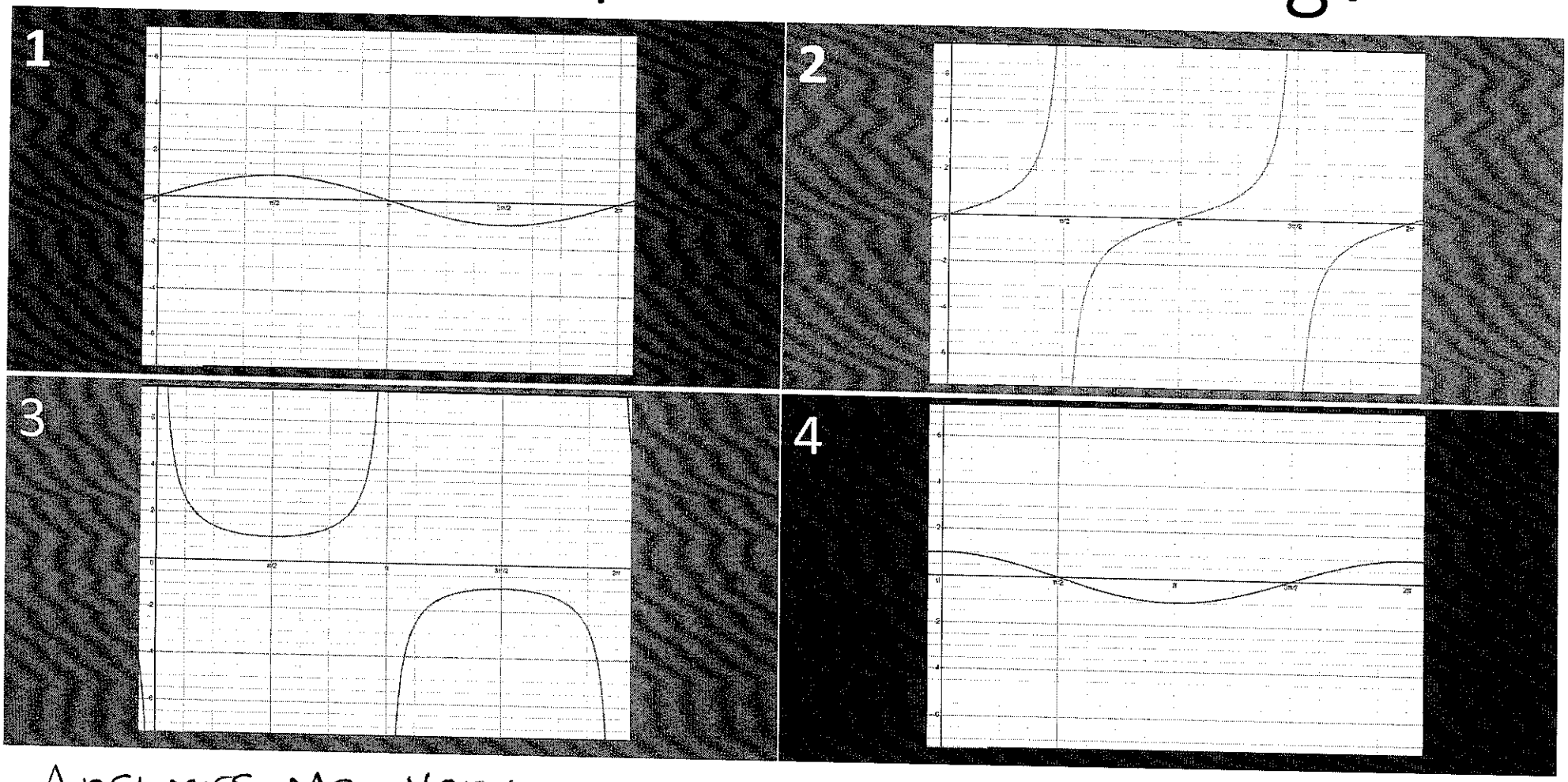

Answers May Very

Ex. #2 because #'s 1, 3, 4 are all based off of sine/cosine graphs

Ex. # 3 because # 1, 2, 4 all have x-intercepts.

etc!